Name: My Math Homework – Q3:3 Week of:

| Monday | Tuesday |
| --- | --- |
| Color all of the triangles. 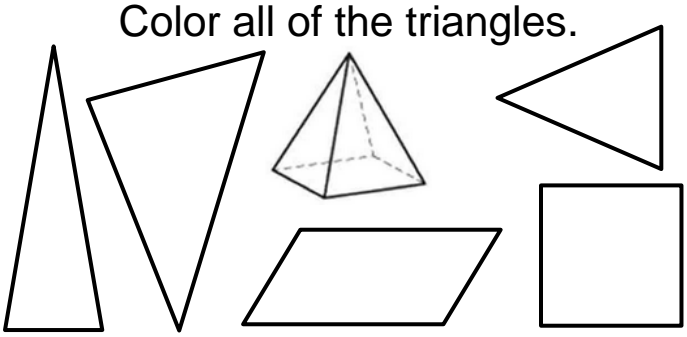 | Name the shape. 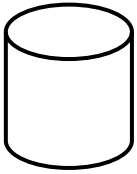 _____ _____ _____ |
| Fill in the missing numbers. 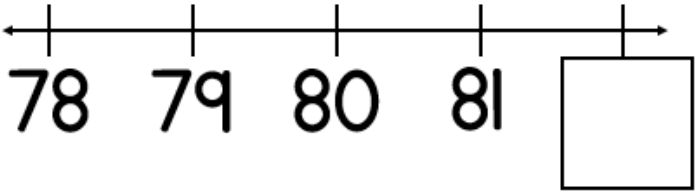  | How many? 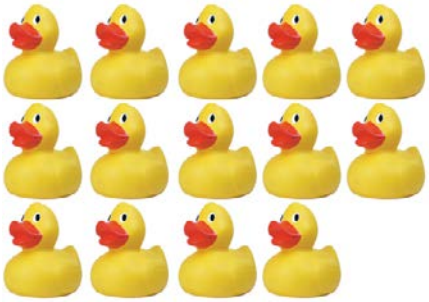 _____ _____ _____ |
| Circle a group of ten. How many are leftover? 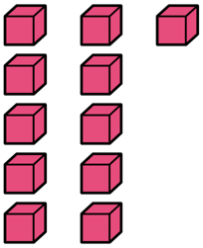 _____ _____ _____ | How many blocks are there? Circle a group of ten to help you count. 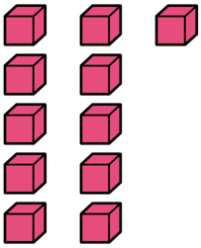 _____ _____ _____ |
| What two numbers make 17? 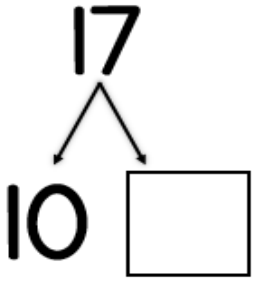  | What two numbers make 13? 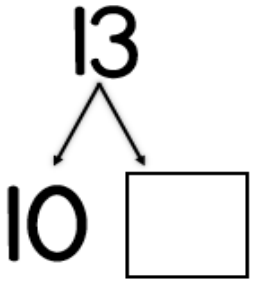  |
| Which group has more? 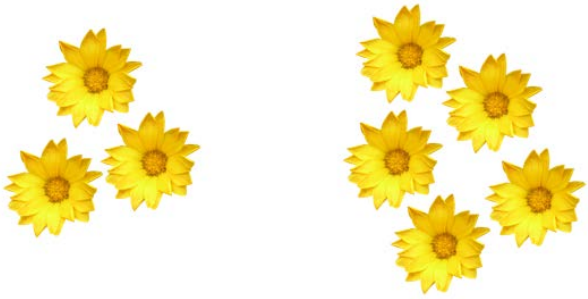 | Which group has more? 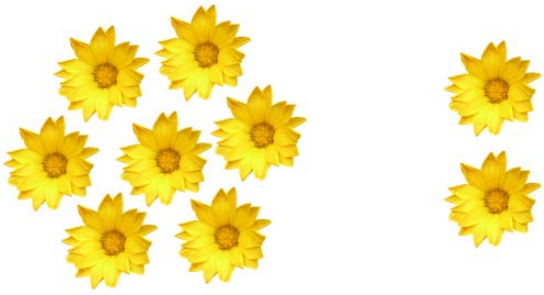 |

© One Stop Teacher Shop

My Math Homework – Q3:3

| Wednesday | Thursday |
| --- | --- |
| Color all the shapes with 4 sides. | Is the shape flat or solid? |
| Fill in the missing number. | How many? |
| How many? | Draw 13 using the ten frames. |
| Fill in the missing number? | Fill in the missing number? |
| Which group has less? | Which group has less? |

© One Stop Teacher Shop

Answer Key - My Math Homework – Q3:3

| Monday | Tuesday |
|---|---|
| Color all of the triangles. 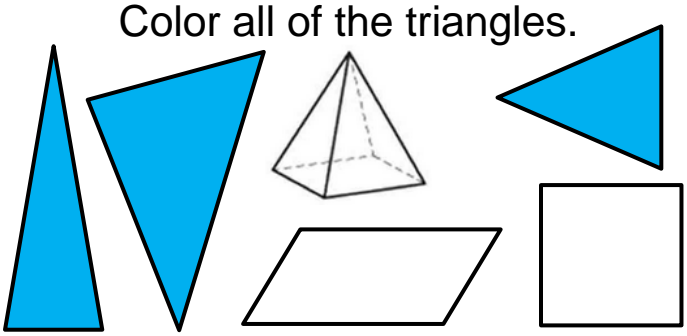 | Name the shape. 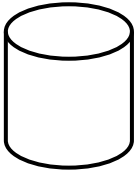 Cylinder |
| Fill in the missing numbers. 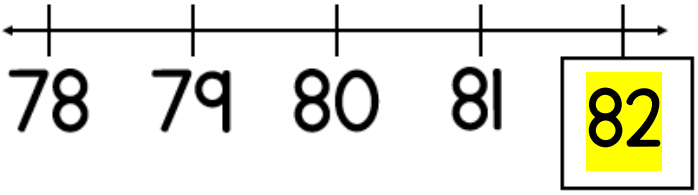  | How many? 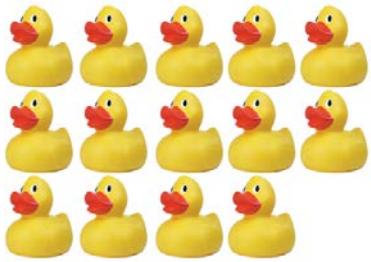 14 |
| Circle a group of ten. How many are leftover? 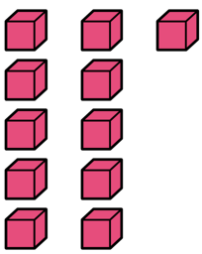 1 | How many blocks are there? Circle a group of ten to help you count. 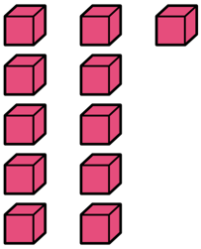 11 |
| What two numbers make 17? 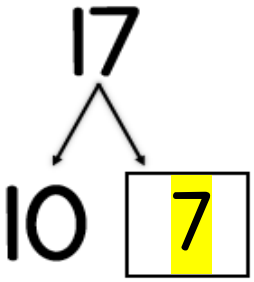  | What two numbers make 13? 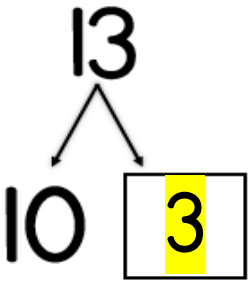  |
| Which group has more? 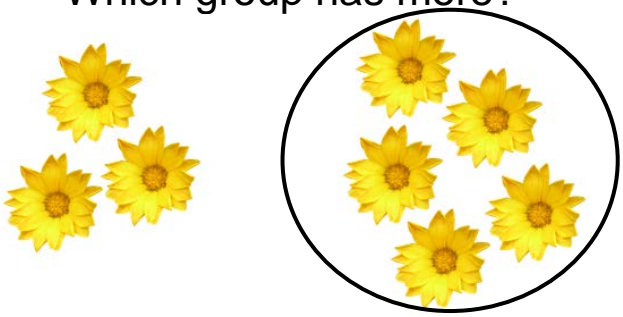 | Which group has more? 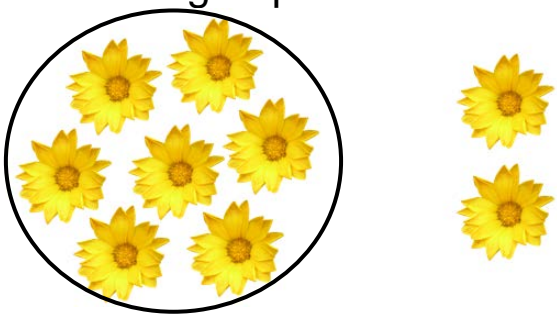 |

© One Stop Teacher Shop

Answer Key - My Math Homework – Q3:3

| Wednesday | Thursday |
|---|---|
| Color all the shapes with 4 sides. 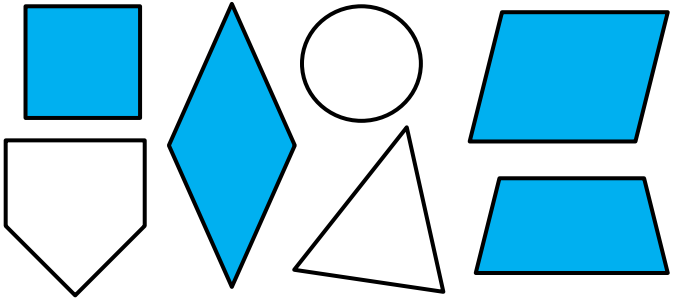 | Is the shape flat or solid? 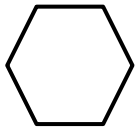 Hexagon |
| Fill in the missing number. 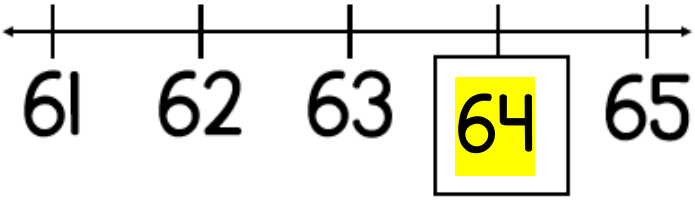  | How many? 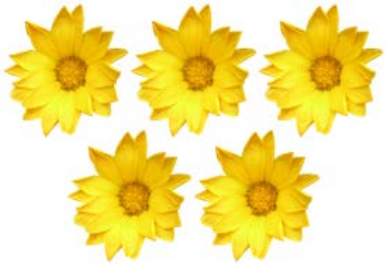 5 |
| How many? 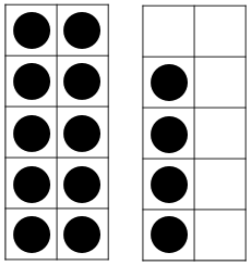 14 | Draw 13 using the ten frames. 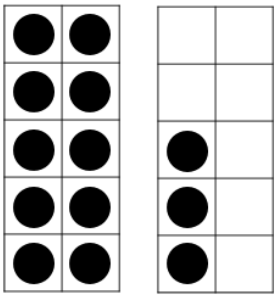 |
| Fill in the missing number? 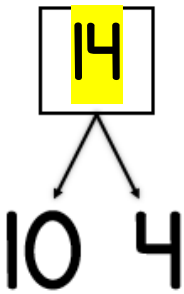  | Fill in the missing number? 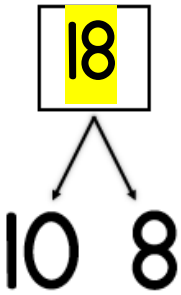  |
| Which group has less? 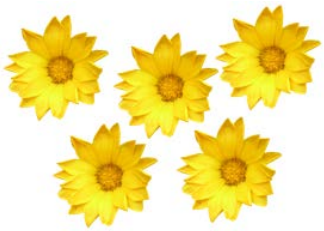 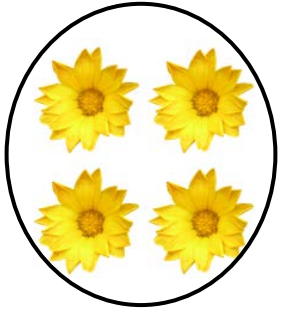 | Which group has less? 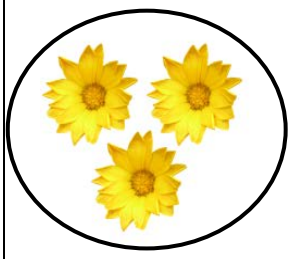 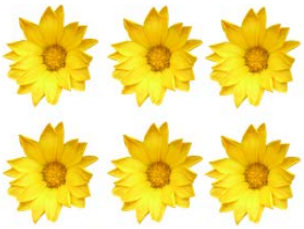 |

© One Stop Teacher Shop